Sample Lesson

1.

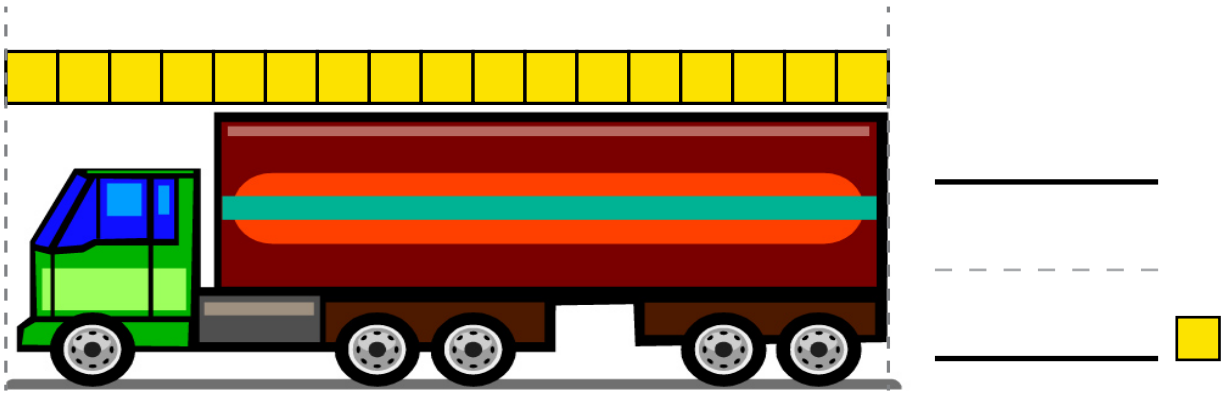

2.

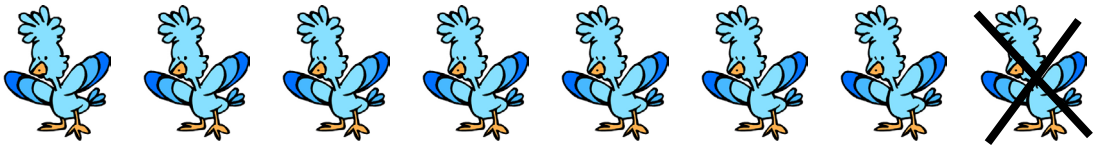

____ − ____ = ____ 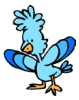

3.

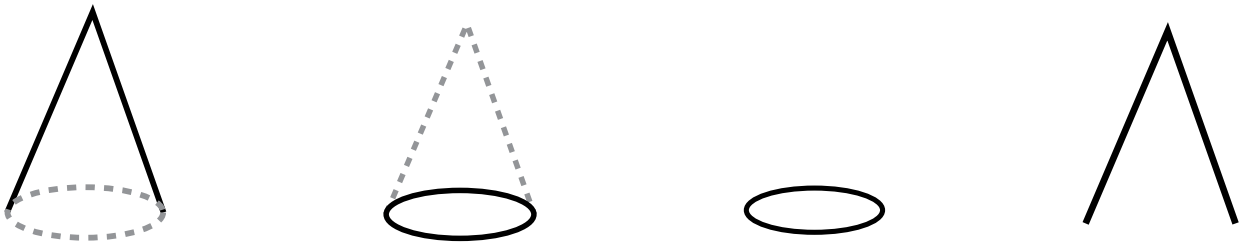

Directions:

1. How many squares long is the truck? Write the number on the line.
2. There were 8 birds. 1 flew away. How many birds are left? Fill in the number sentence.
3. Trace the lines to complete the first two cones. Draw the missing parts of the last two cones.

4.

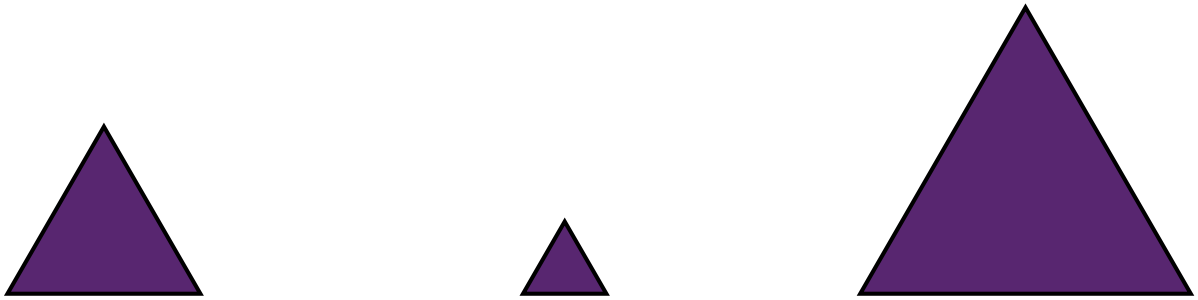

5.

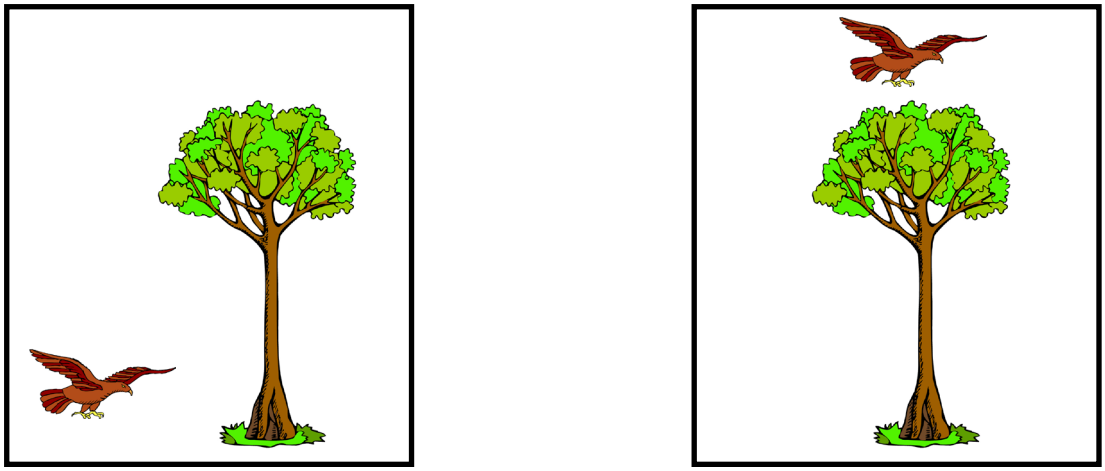

6.

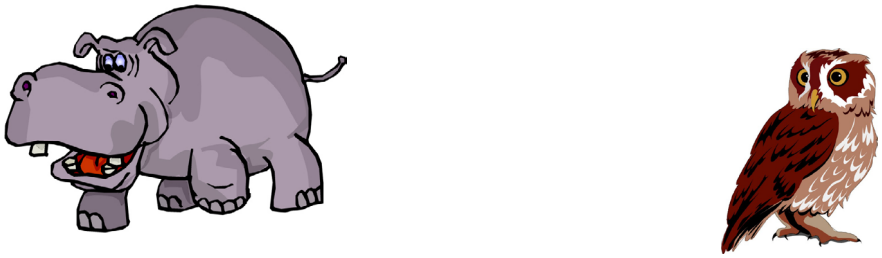

Directions:

4. Circle the **smallest** triangle.
5. Circle the picture that shows the bird **above** the tree.
6. Circle the object that is **heavier**.